EYFS Home Learning Pack 2

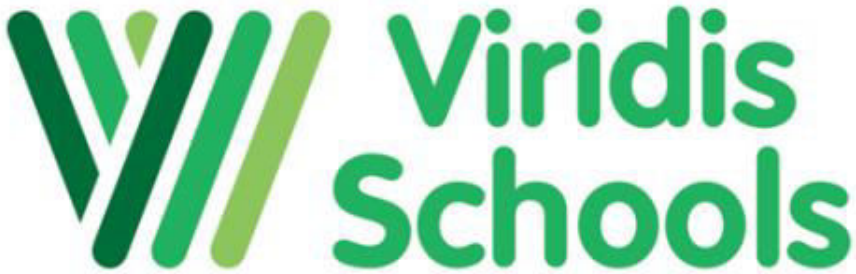

Name: _____

The Federation of

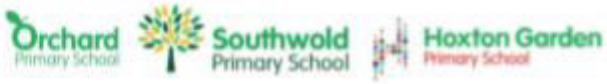

Literacy

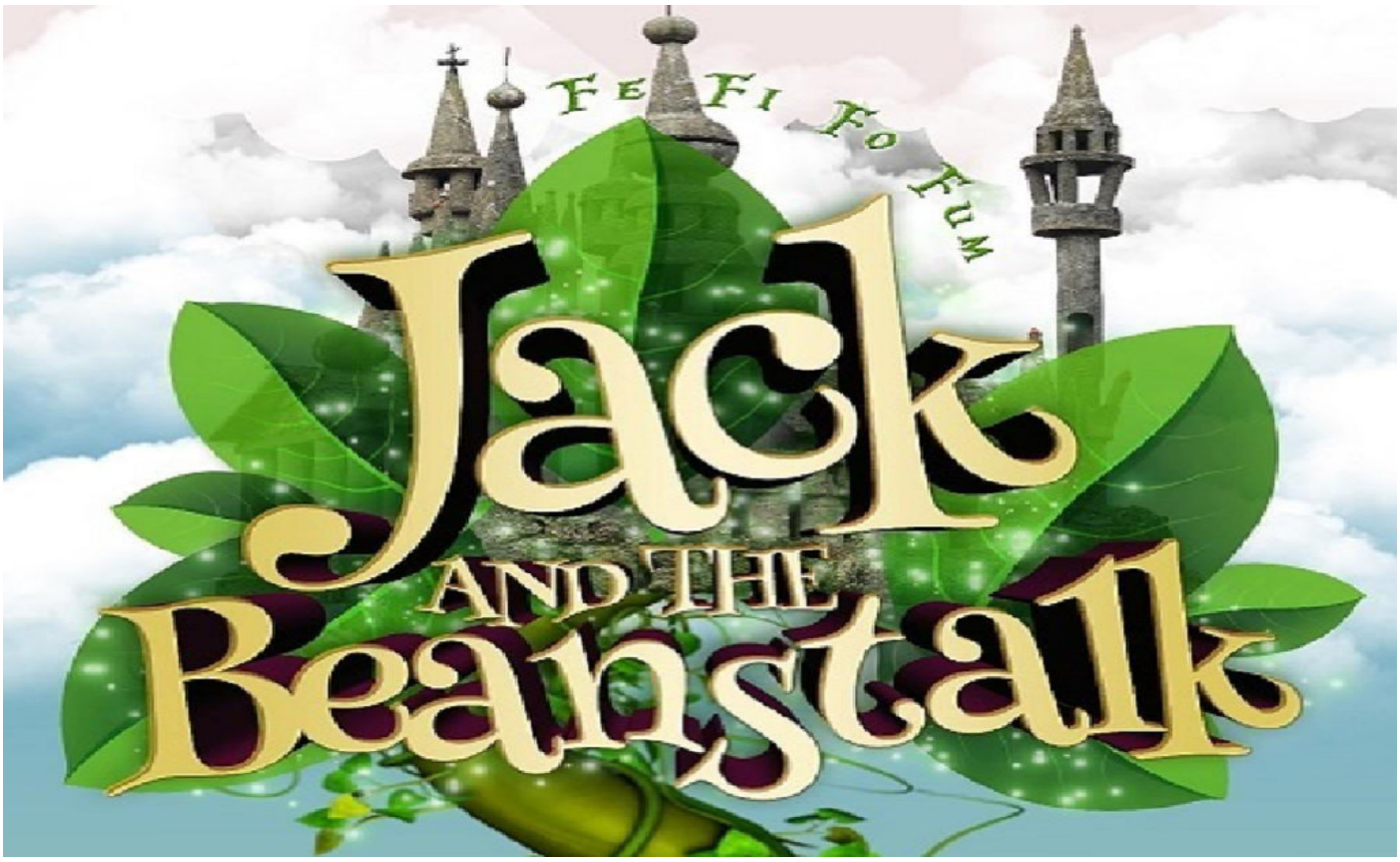

Follow the link below to listen to the story of Jack and the beanstalk with an adult.

https://www.youtube.com/watch?v=_LY0UVBLq7Q

Why was Jack's mother angry?

What did Jack do wrong?

Why do you think he sold the cow?

How did Jack's mother feel when she saw the beans?

Use the pictures below to create a

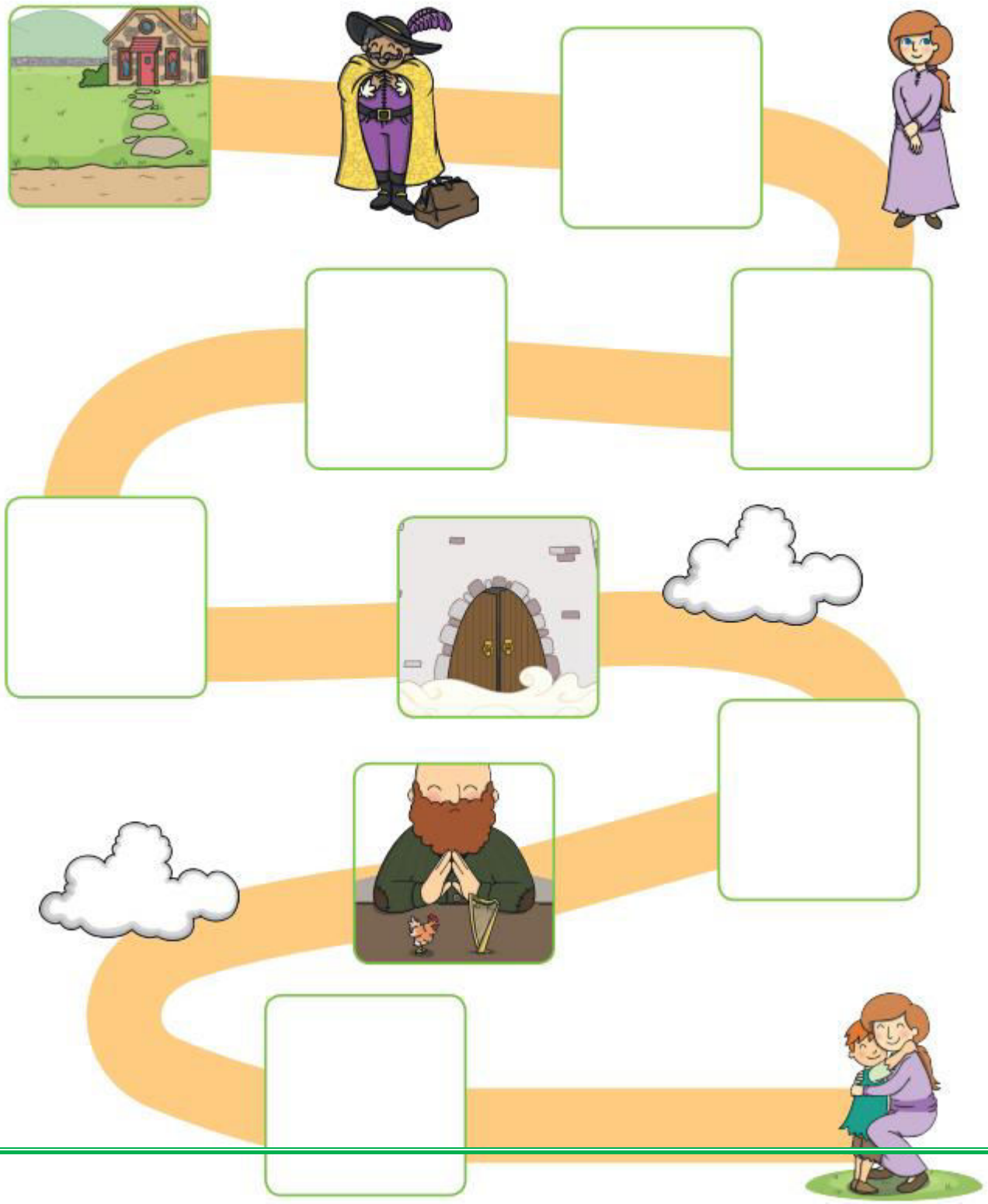

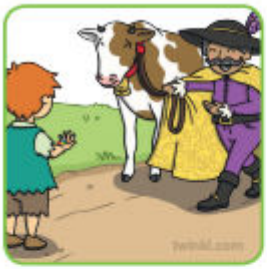

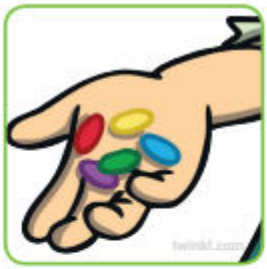

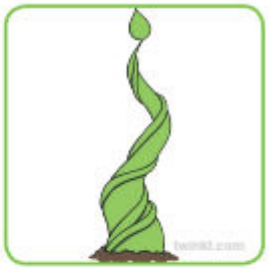

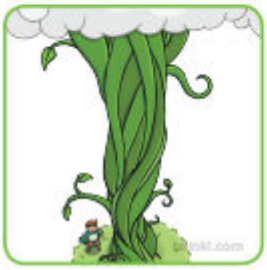

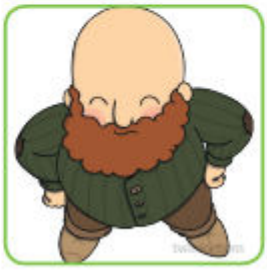

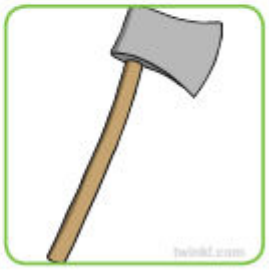

story map of Jack and the beanstalk.

Can you show an adult your story map and use the following time connectives to retell the story?

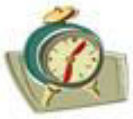

Time Connectives

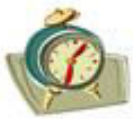

	Later	
First	In the end	In due course
Next	Finally	At first
Just then	After a while	Until then
Meanwhile	Immediately	After that
When	Eventually	In the mean time
Before long	After some time	Once

Now that you have retold the story, it is time to write a sentence about each part of the story. Don’t forget finger spaces between words.

cottage 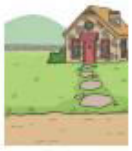

cow 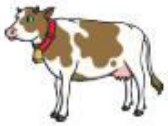

Jack 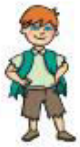

magic beans 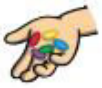

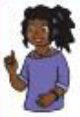 sound it out

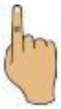 finger spaces

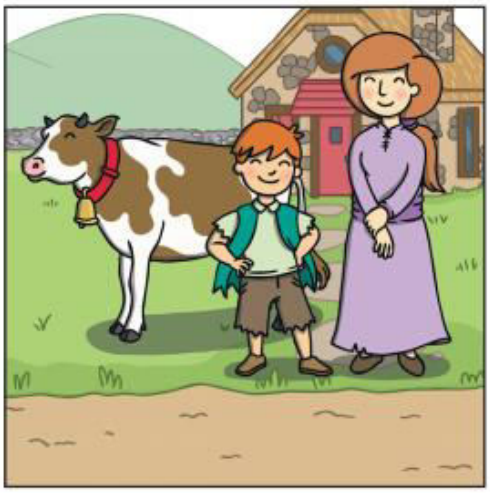

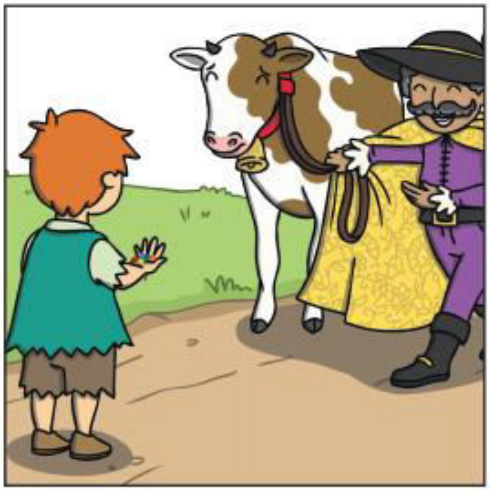

● full stop

magic beans 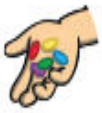

window 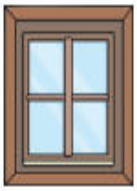

climb 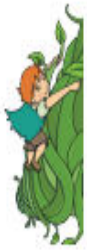

beanstalk 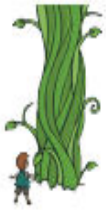

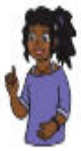

sound it out

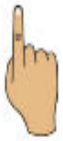

finger spaces

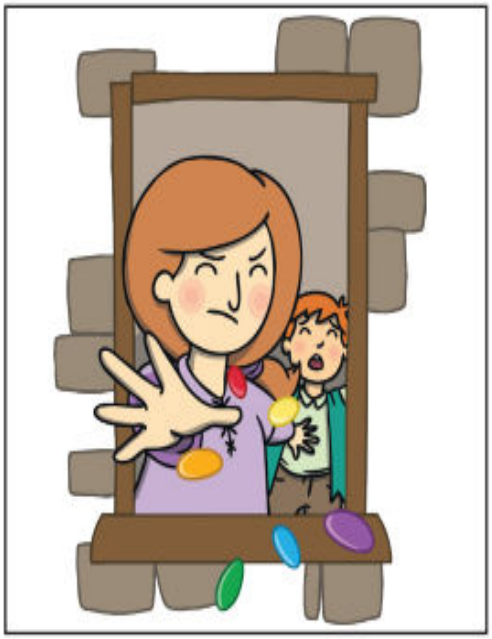

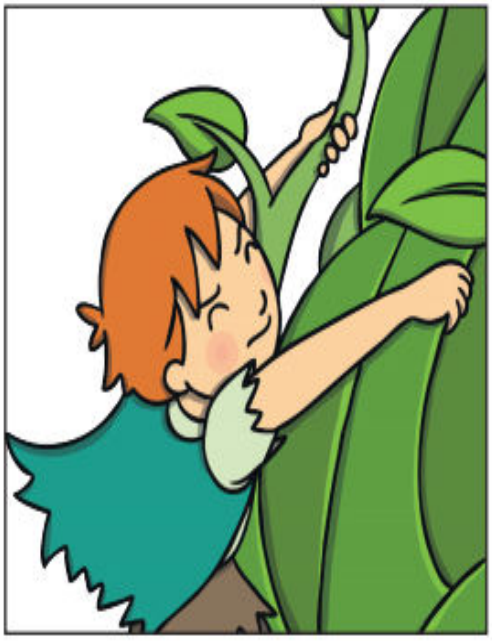

full stop

castle 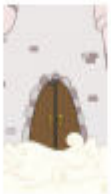

giant 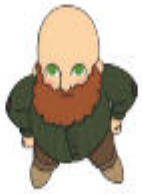

hen 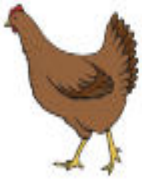

golden egg 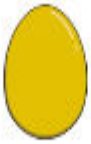

harp 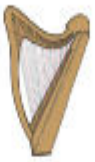

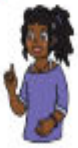

sound it out

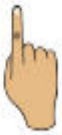

finger spaces

full stop

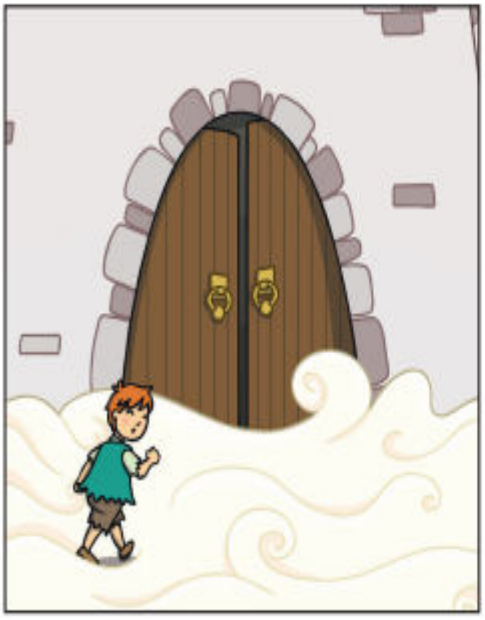

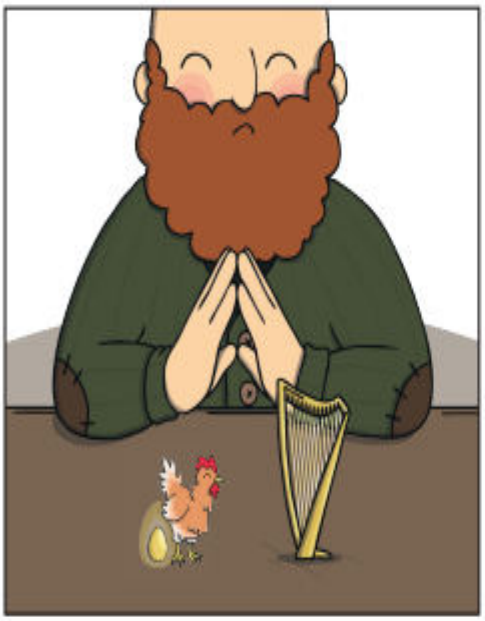

Can you write a letter to Jack explaining what he did wrong?

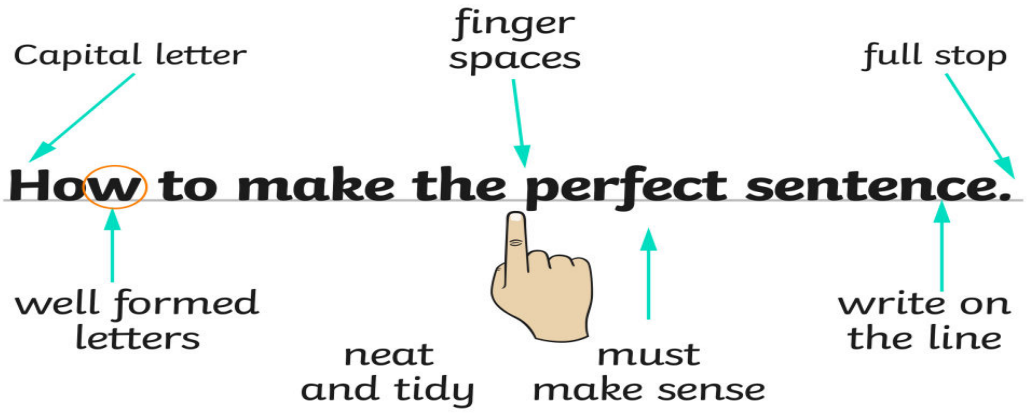

Dear Jack…..

_____

_____

_____

_____

_____

_____

From….

_____

Understanding the world

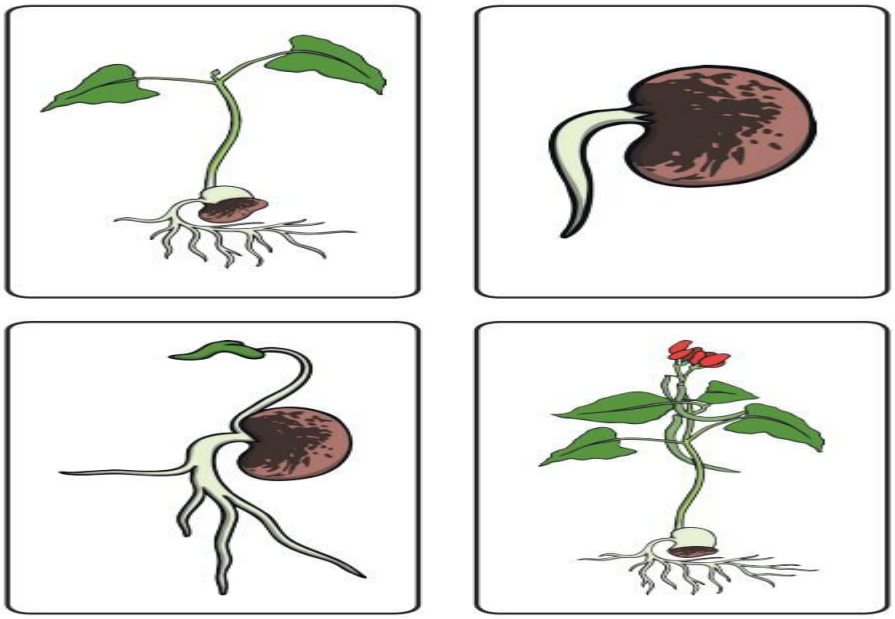

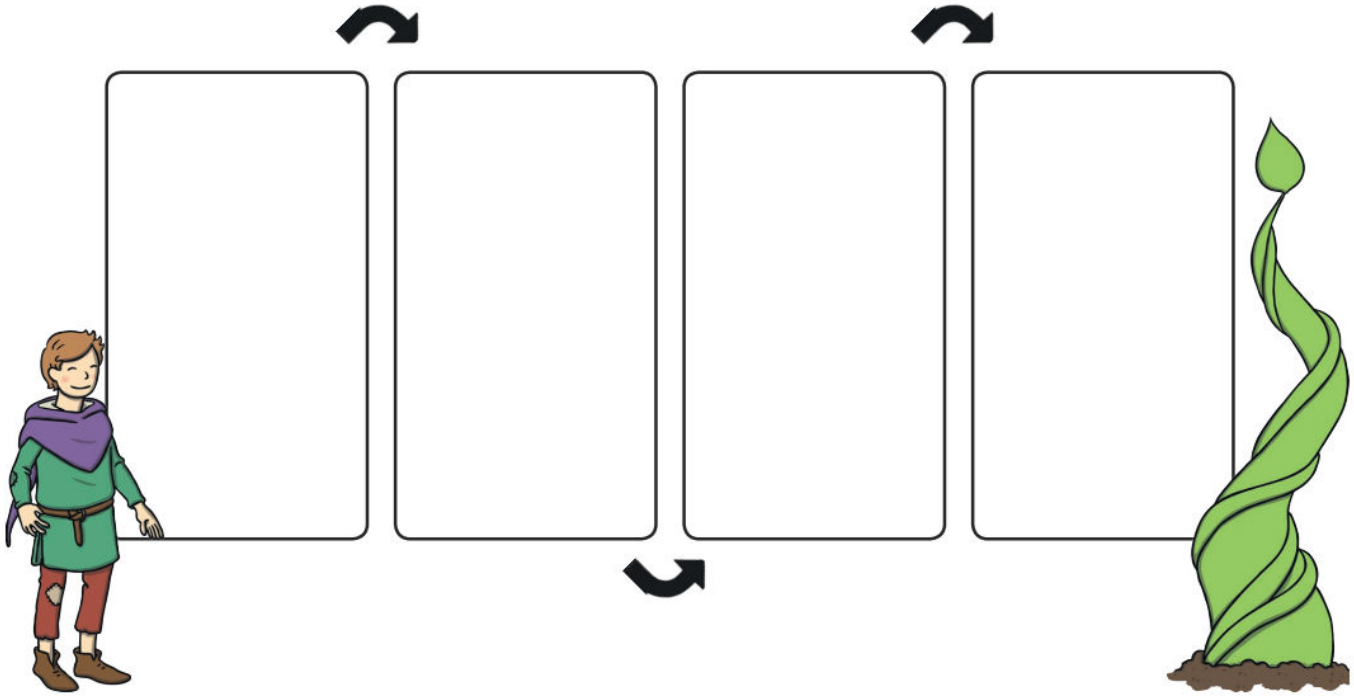

Use the pictures below to order the life cycle of Jack's beanstalk.

Number

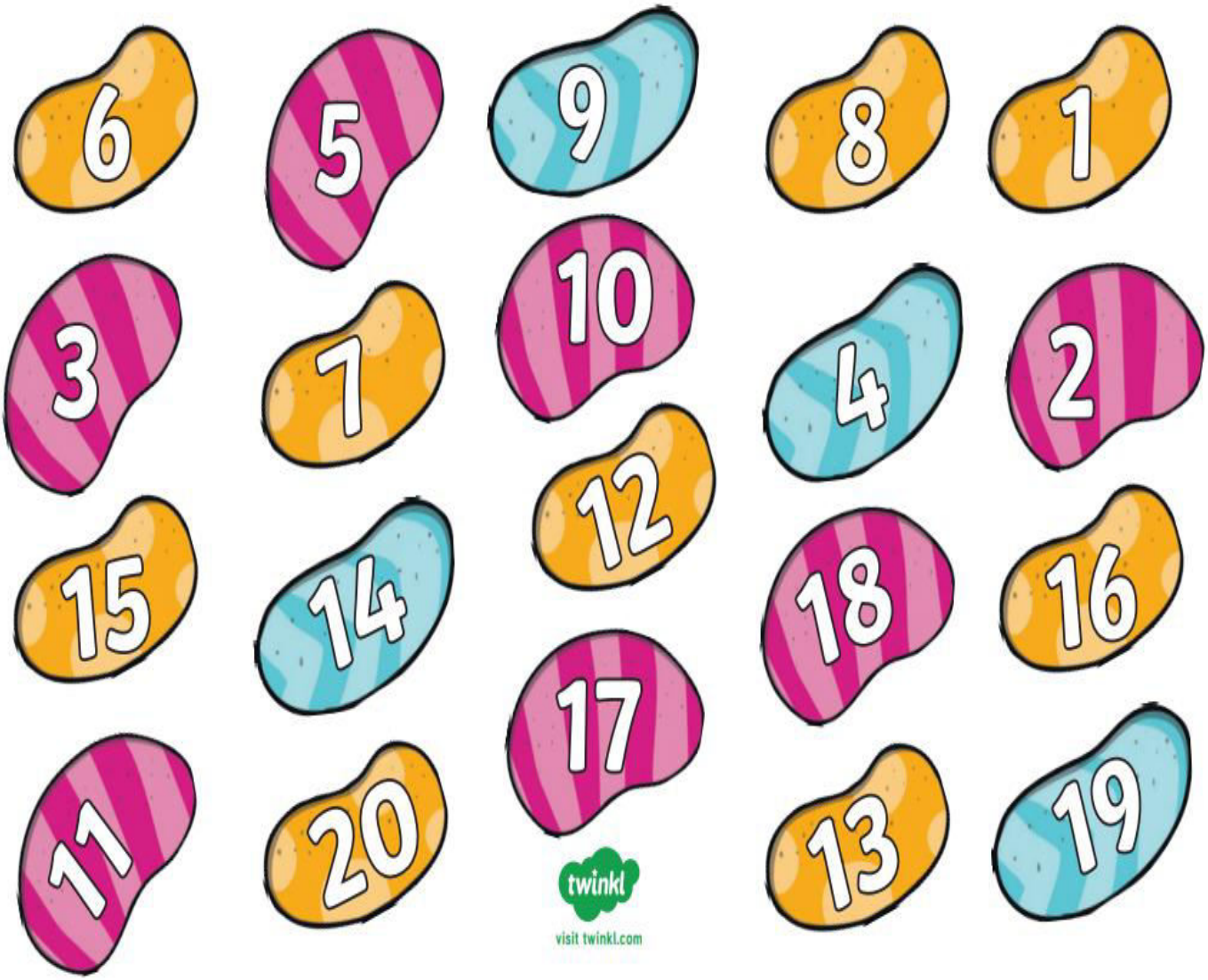

Cut out the numbers below and stick them into the right order.

6
5
9
8
1
3
7
10
4
2
15
14
12
18
16
11
20
17
13
19
twinkl
visit twinkl.com

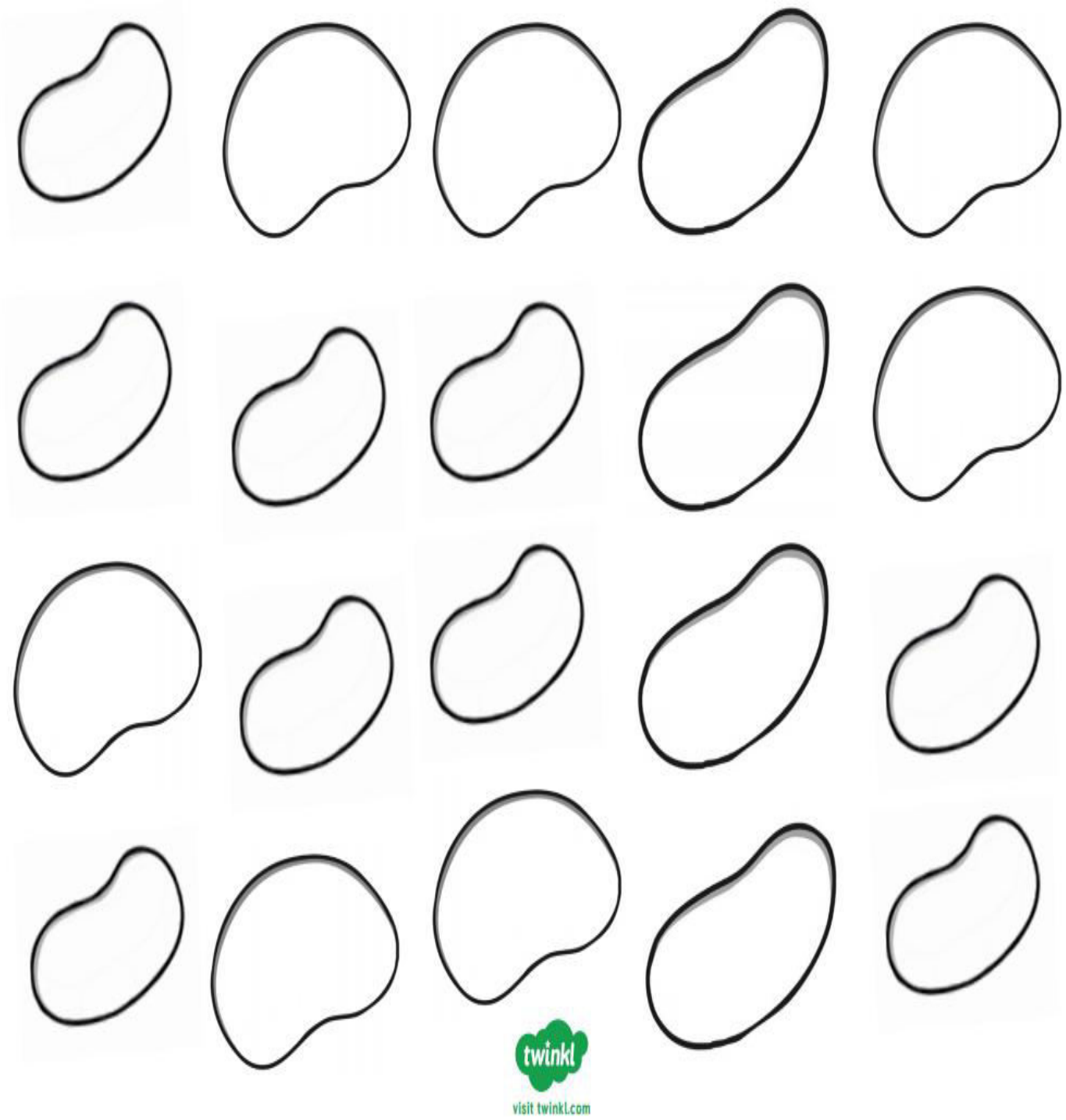
twinkl
visit twinkl.com

Can you double the numbers below?

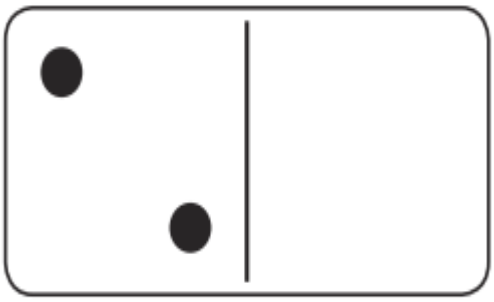

Double 2 is _____ .

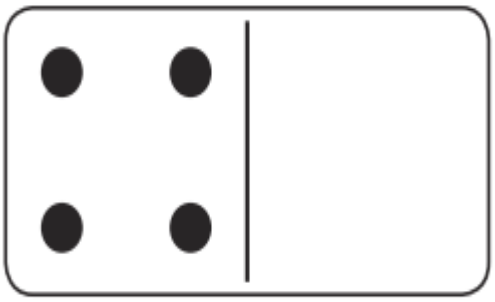

Double 4 is _____ .

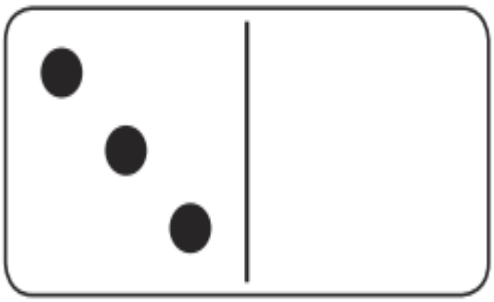

Double 3 is _____ .

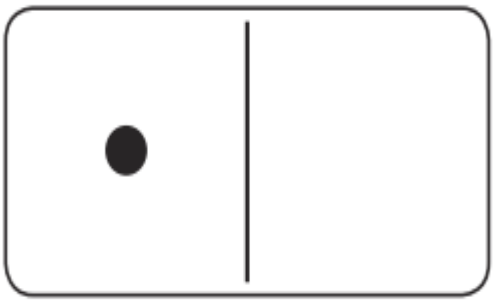

Double 1 is _____ .

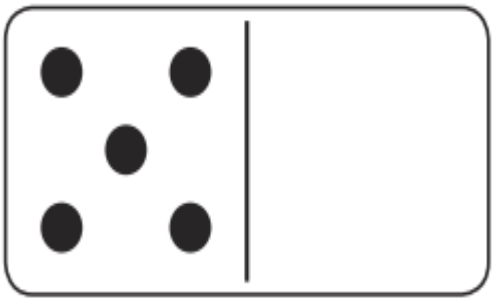

Double 5 is _____ .

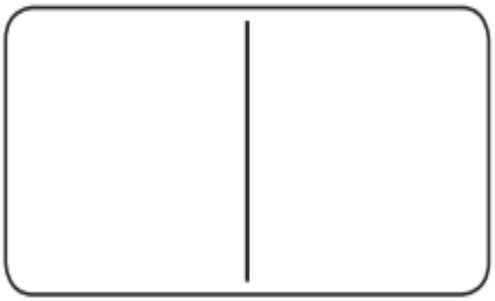

Double 0 is _____ .

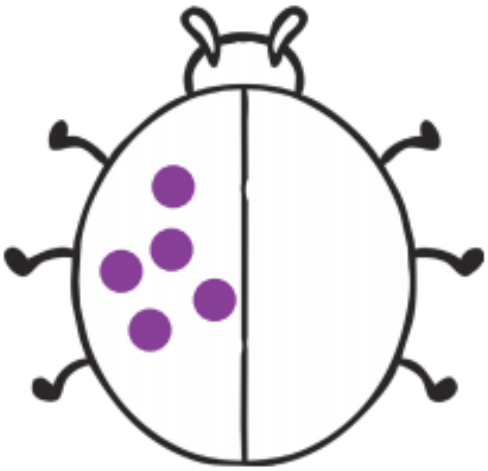

Double 5 is _____

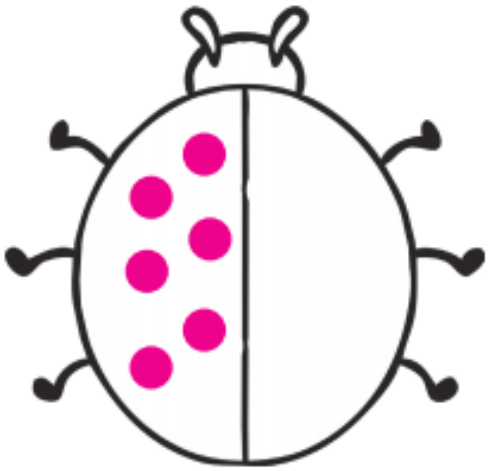

Double 6 is _____

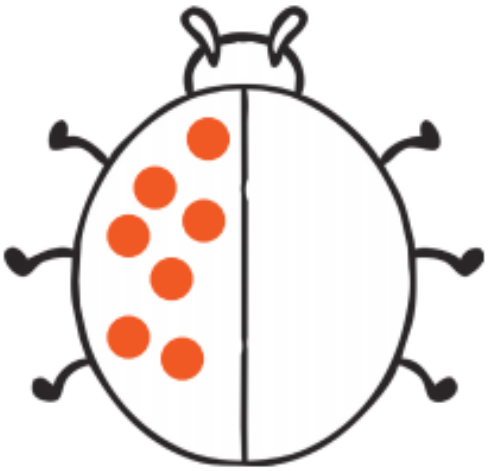

Double 7 is _____

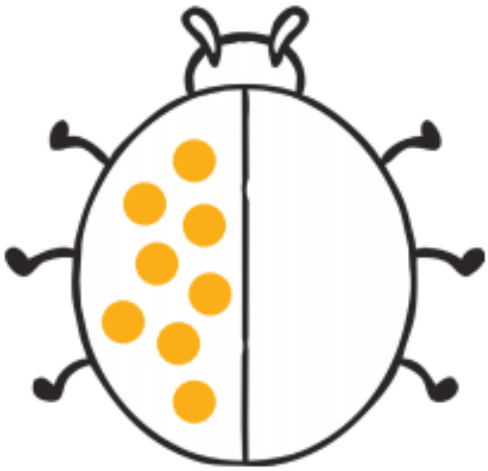

Double 8 is _____

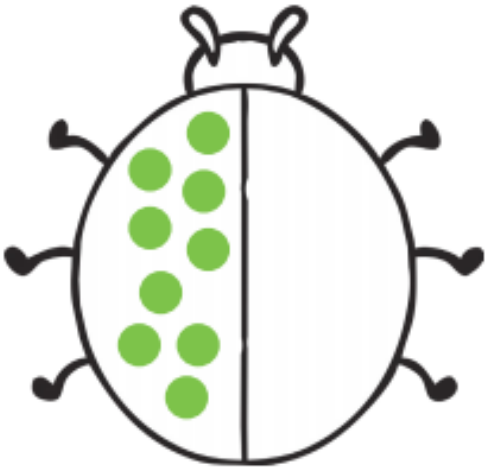

Double 9 is _____

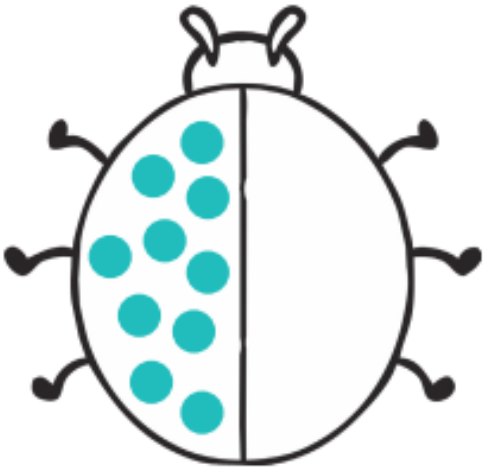

Double 10 is _____

Shape, Space and Measure

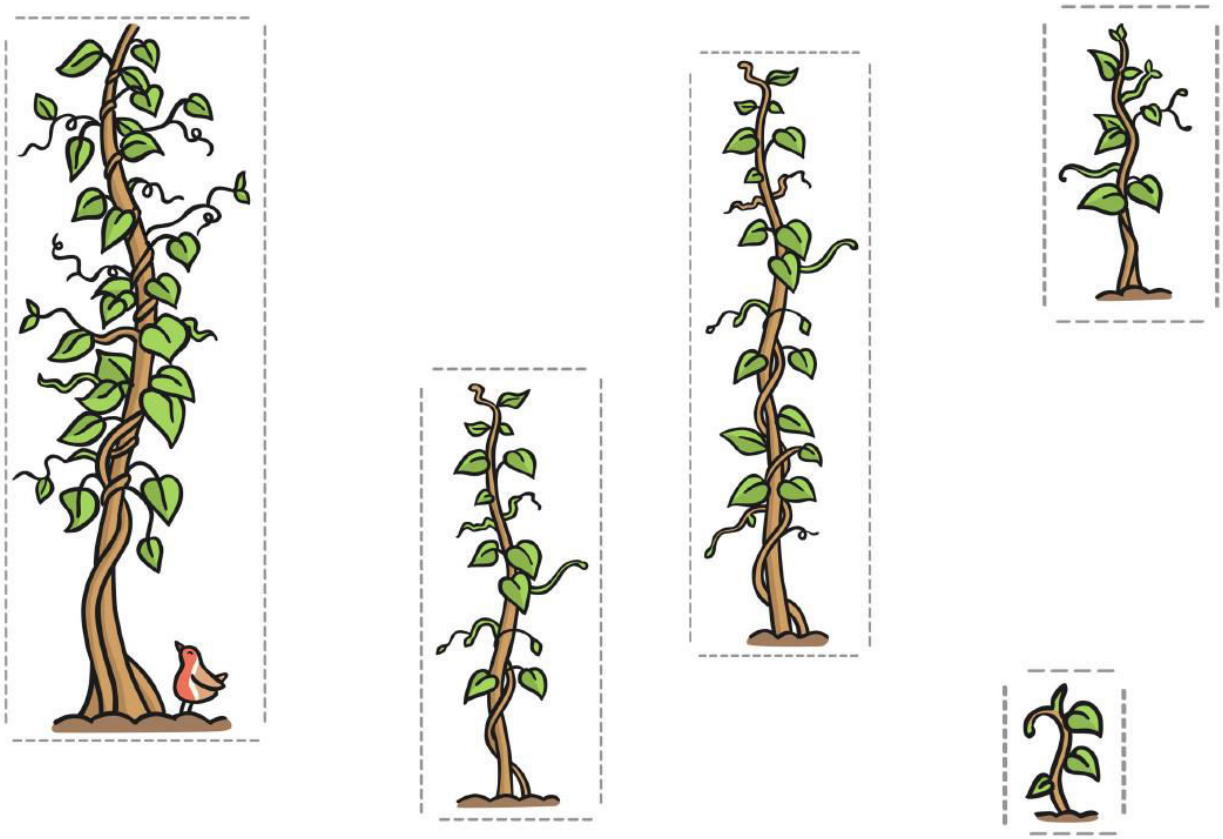

Can you order the beanstalks from shortest to tallest? Make sure you use the correct vocabulary to describe their height. (**tallest, taller, tall, short, shortest**).

Physical development

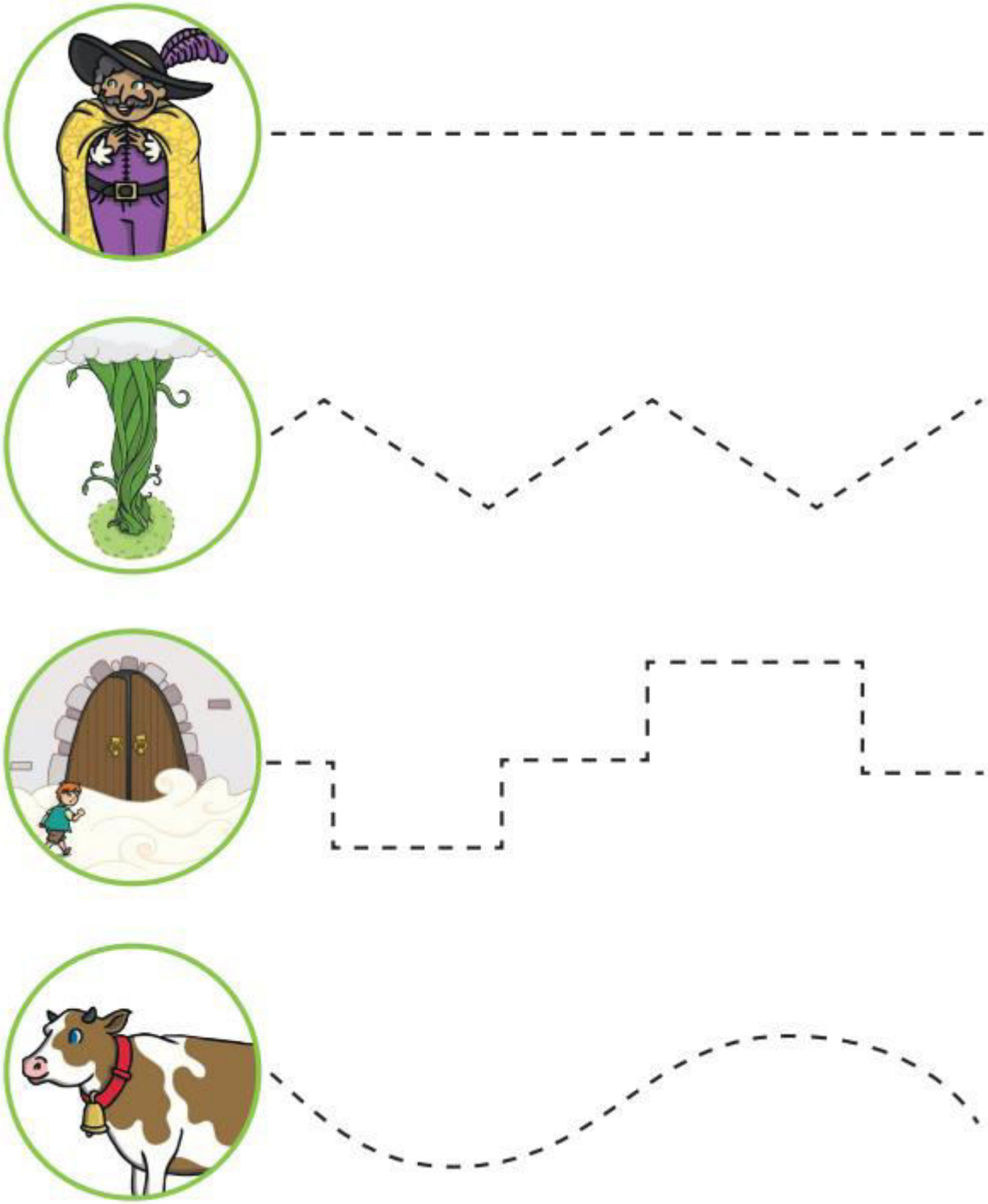

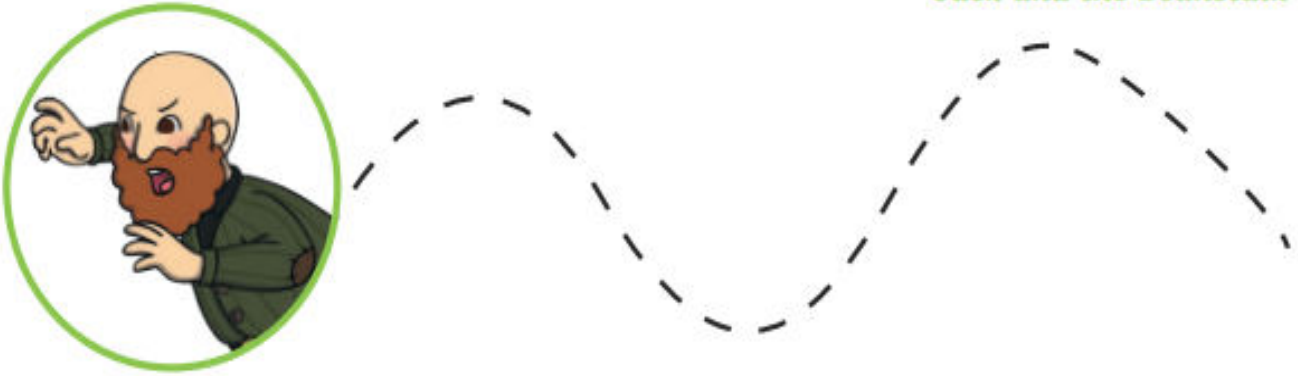

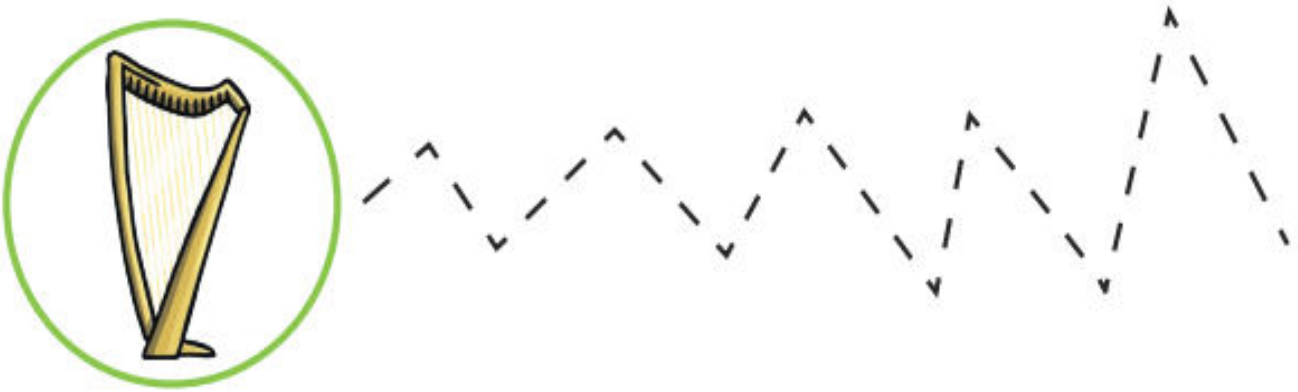

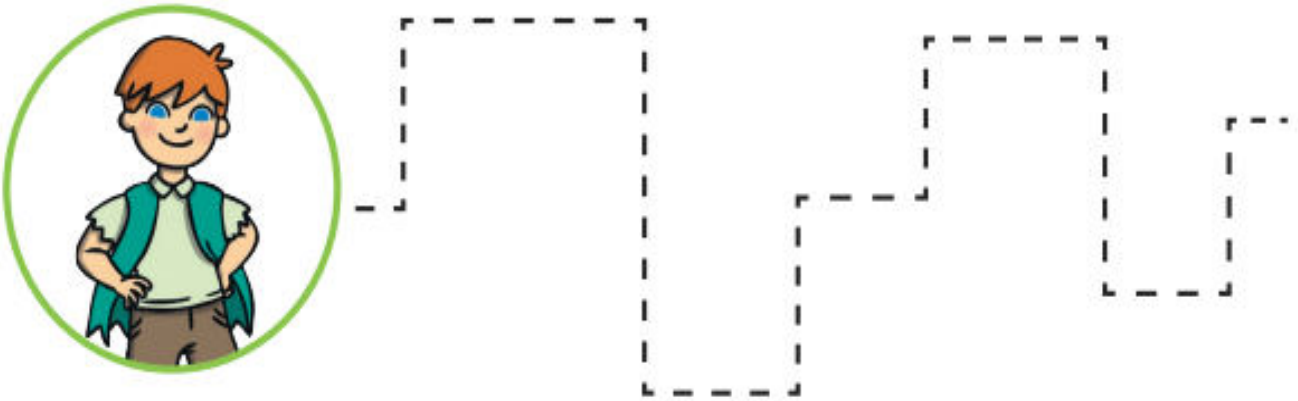

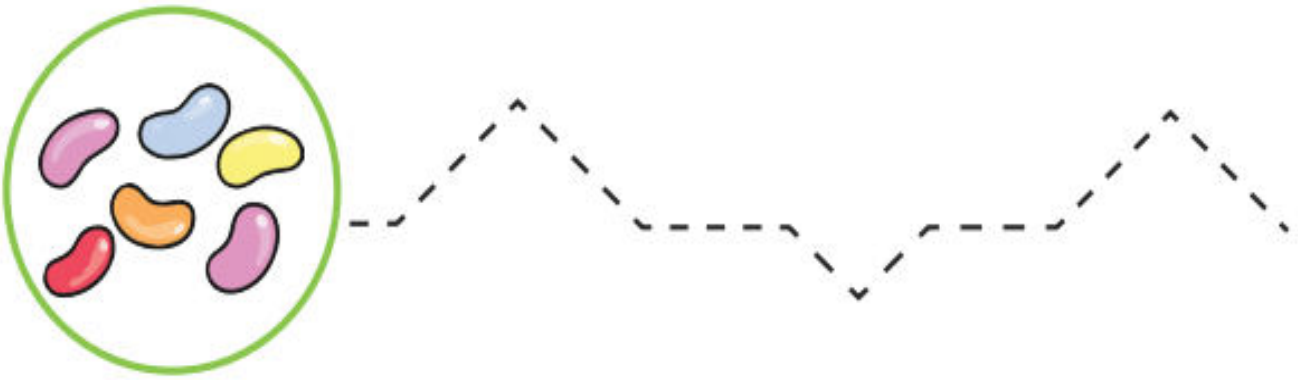

Use your scissors to carefully cut along the dotted lines.